SHRING SHEFFIELD SCHOOL PATNA

Name: _____

CLASS : III

SUBJECT : MATHS

Chapter 1– Number and Numeration

Topic – Introduction to 4 digit Number

PLACE VALUE CHART FOR A 3 DIGIT NUMBER- 378

HUNDREDS	TENS	ONES
3 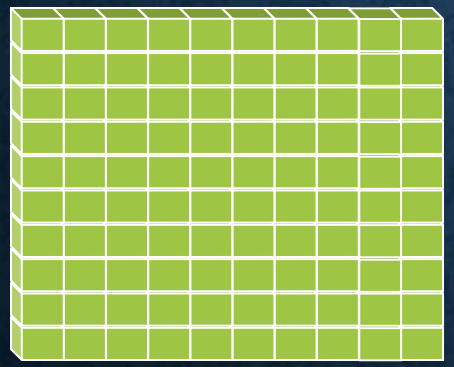	7 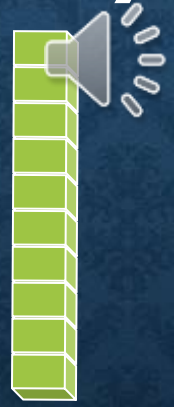	8 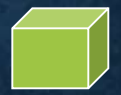

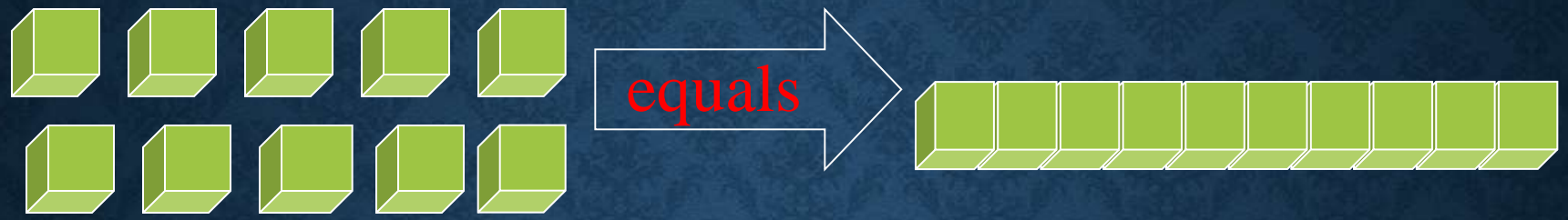

10 ONES

1 TEN

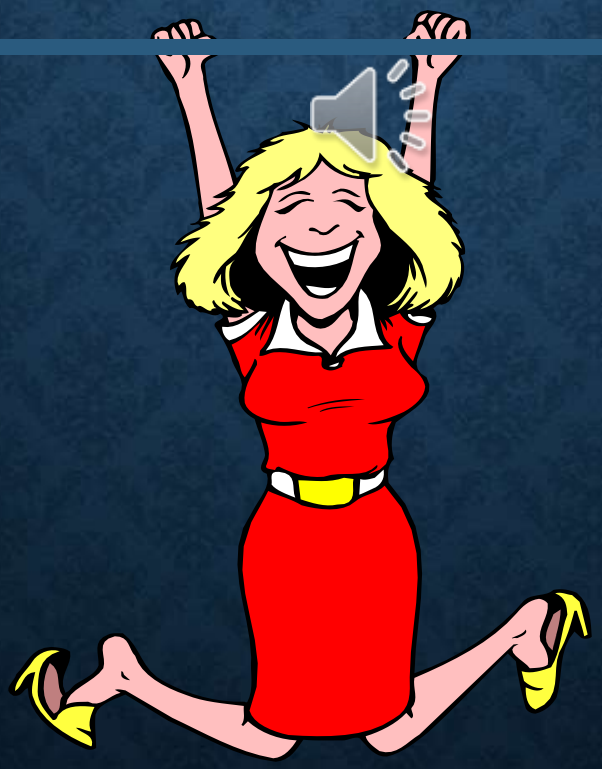

10 ONES

1 TEN

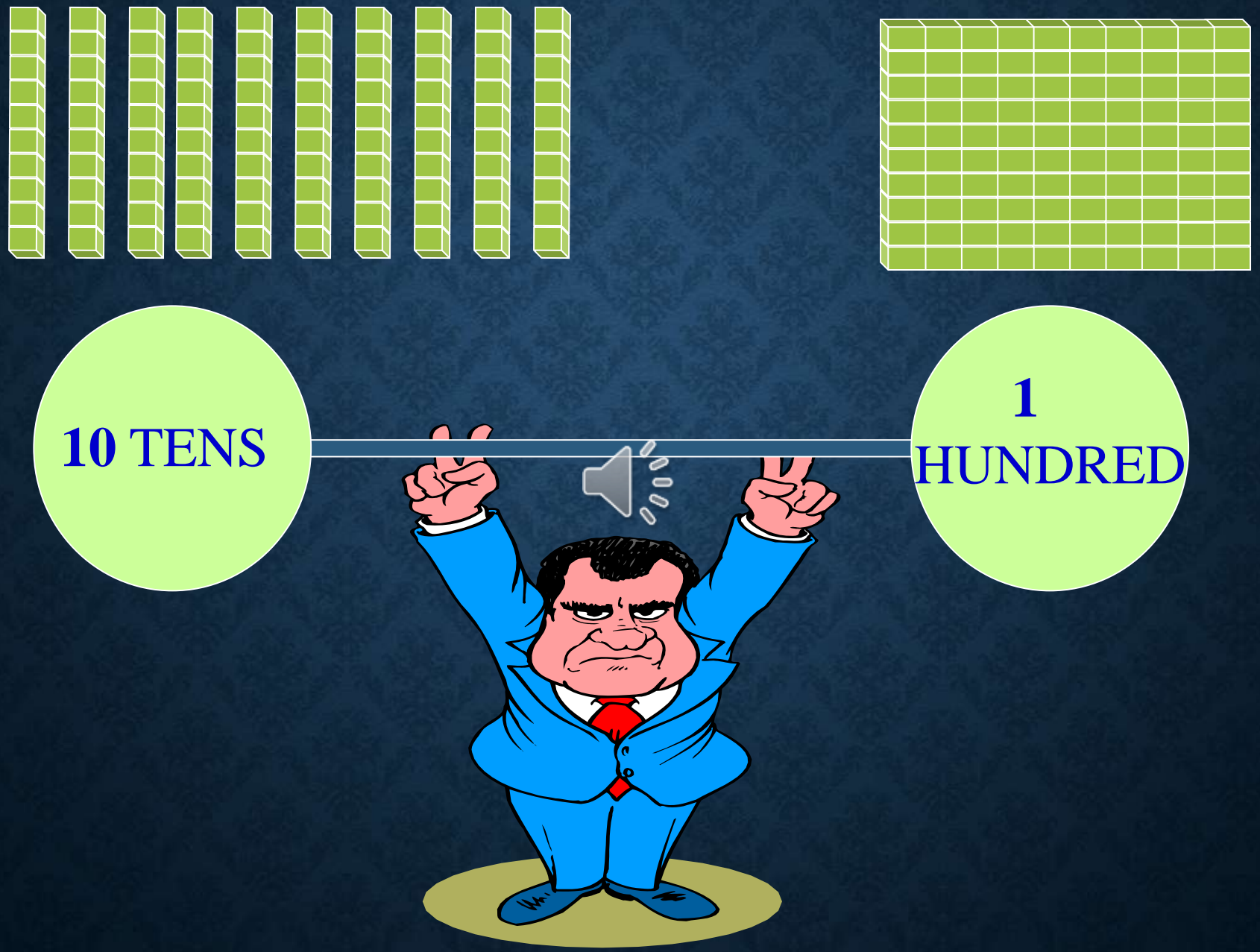
10 TENS
1
HUNDRED

Similarly

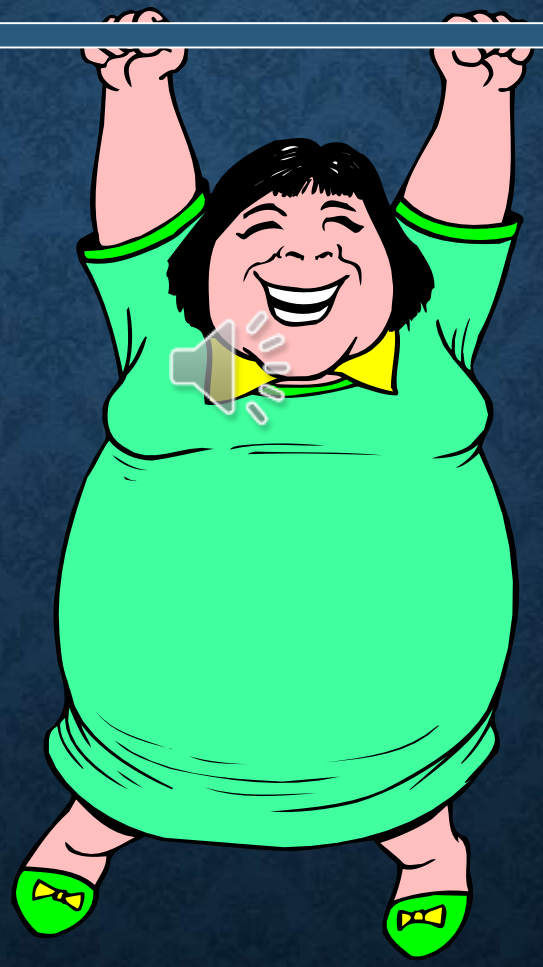

10

HUNDREDS

1

THOUSAND

Place Value Chart for a 4 digit Number

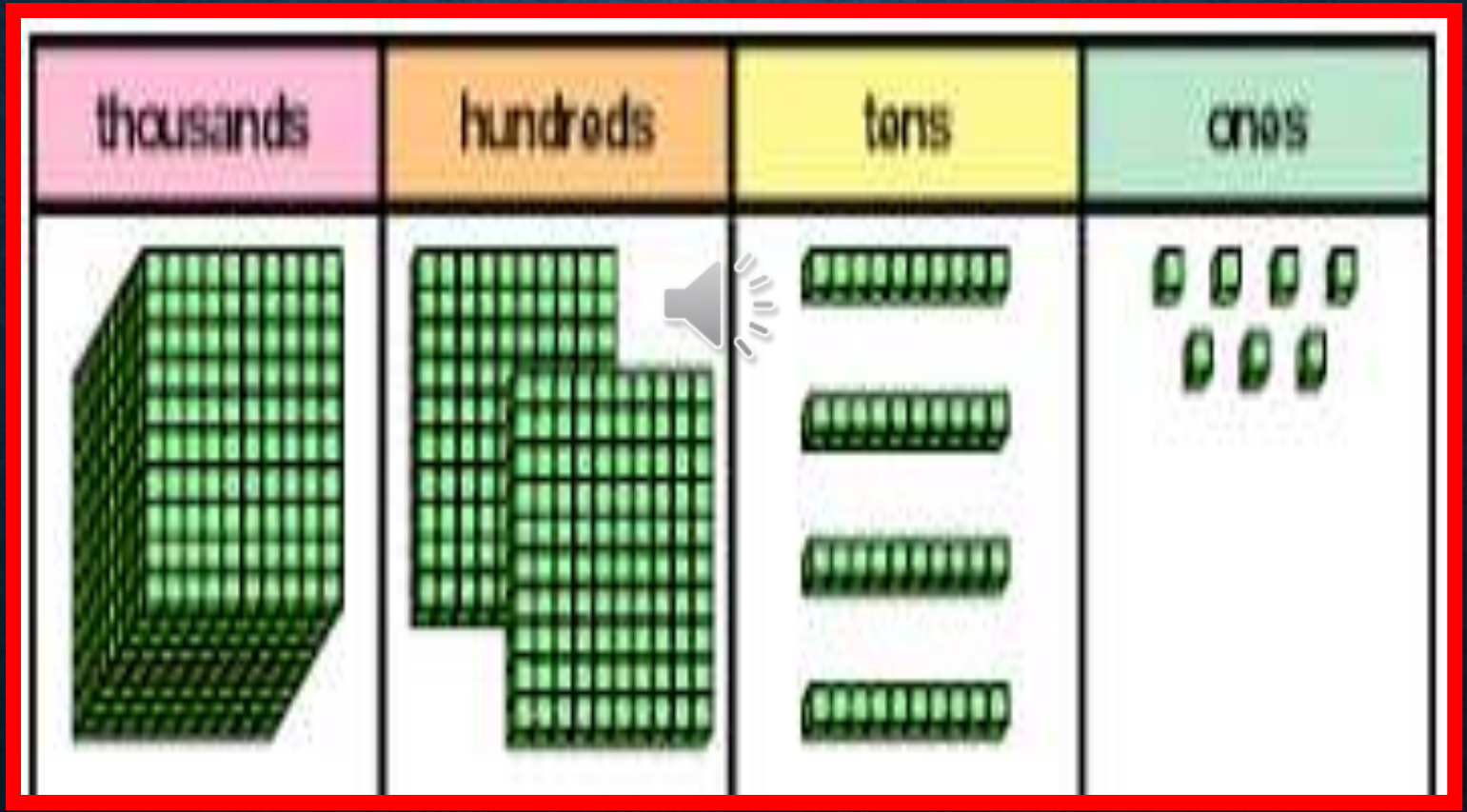

PLACE VALUES OF 4 DIGIT NUMBER 3245

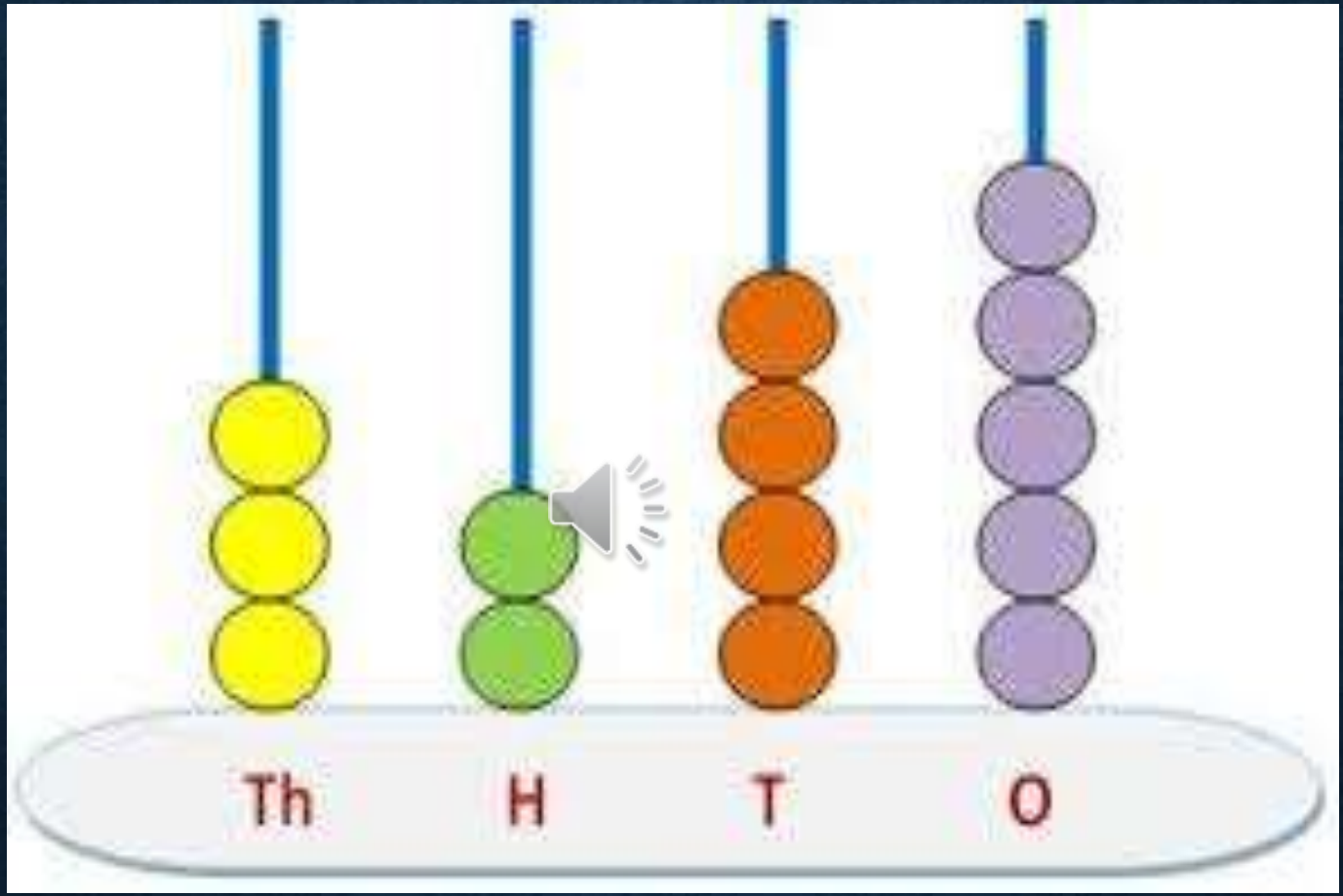

3245

5 Ones or 5

4 tens or 40

2 hundreds or 200

3 thousands or 3000

3 2 4 5

Ex 1.2 (pg 9 in GWN)

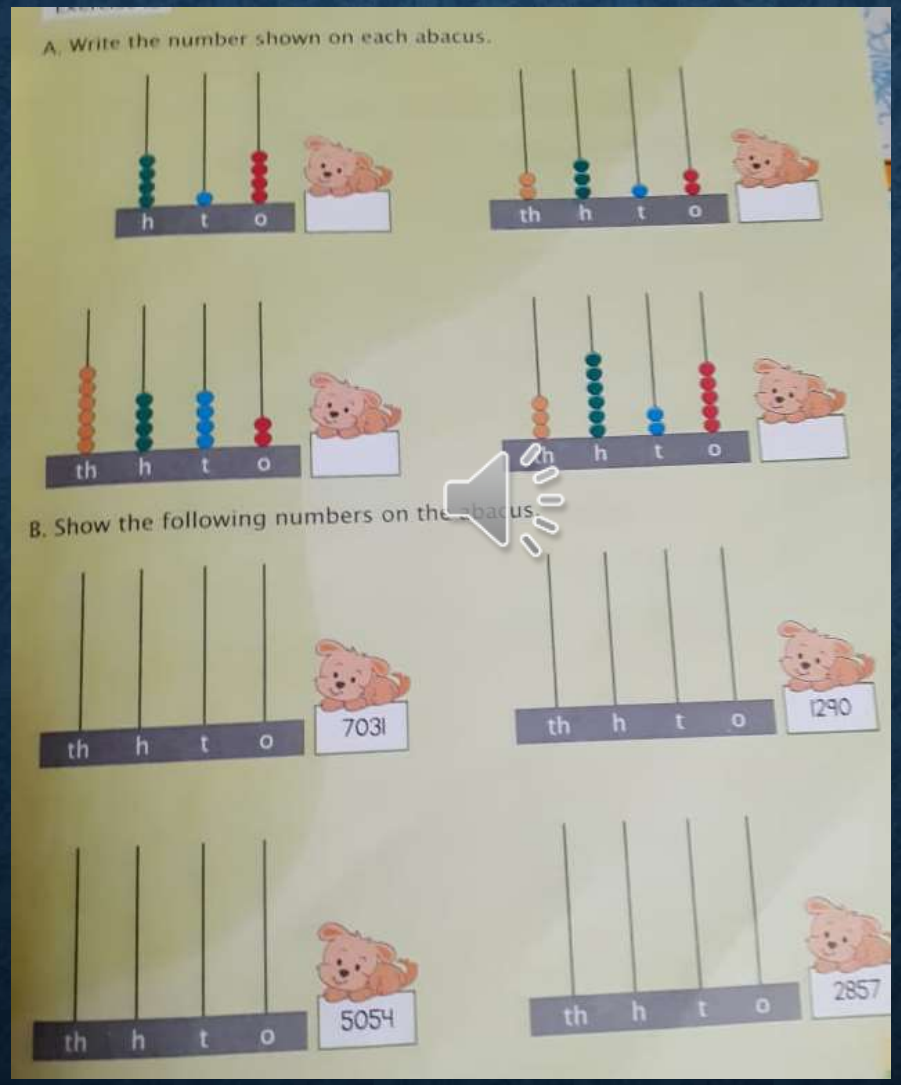

A. Write the number shown on each abacus.

th h t o

th h t o

th h t o

th h t o

B. Show the following numbers on the abacus.

th h t o 7031

th h t o 1290

th h t o 5054

th h t o 2857